# What time is it?

Name : _____ Date : _____

Look at each clock and write the time in the empty box.

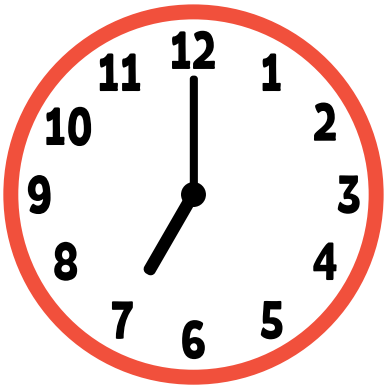

☐ o`clock

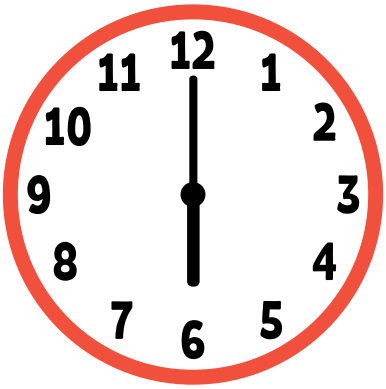

☐ o`clock

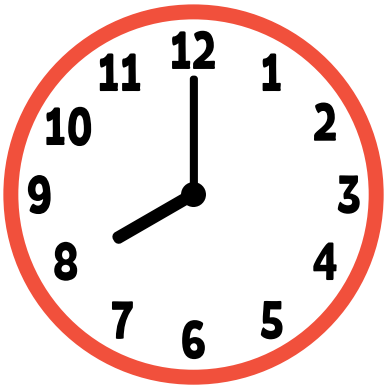

☐ o`clock

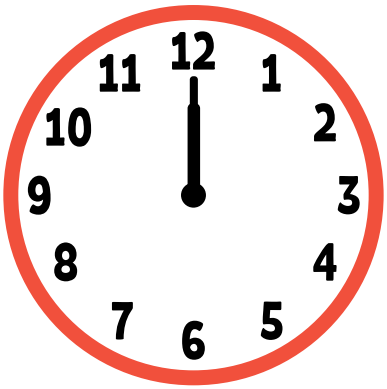

☐ o`clock

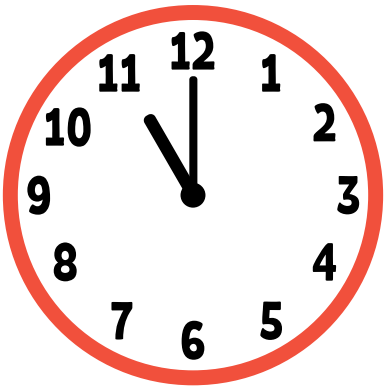

☐ o`clock

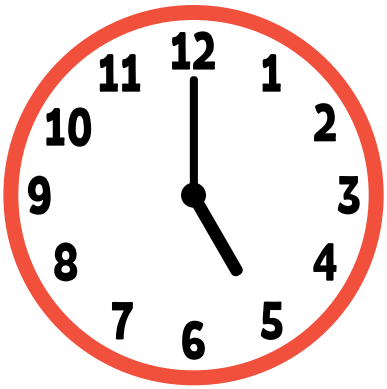

☐ o`clock

Find more educational worksheets at kiddoworksheets.com
Copyright © 2022 - www.kiddoworksheets.com | All rights reserved