What time is it?

Name : _____ Date : _____

Look at each clock carefully and write the time below

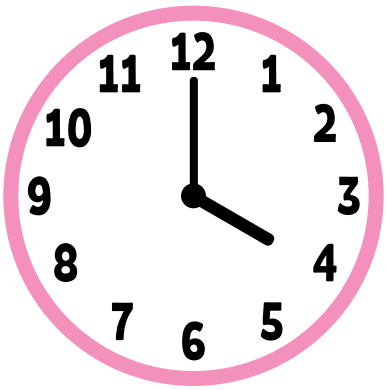

☐ o`clock

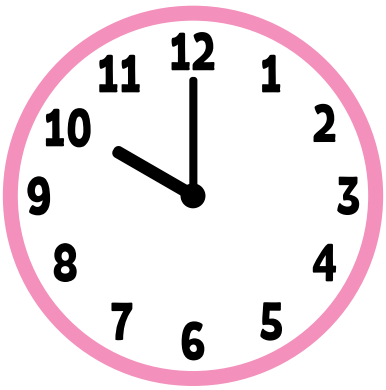

☐ o`clock

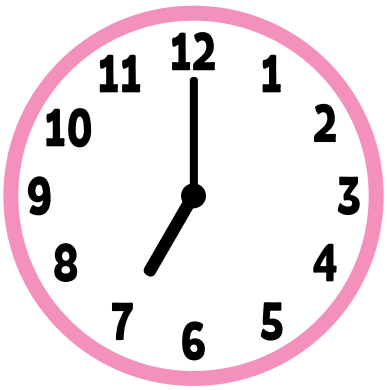

☐ o`clock

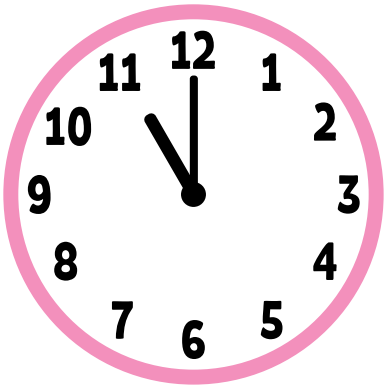

☐ o`clock

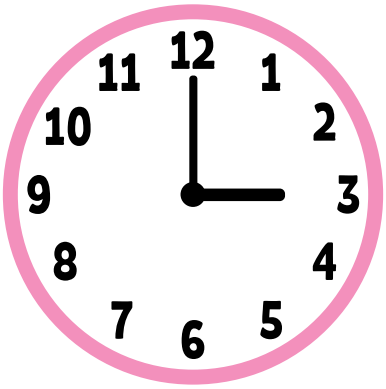

☐ o`clock

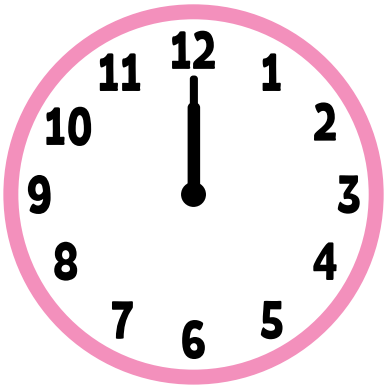

☐ o`clock

Find more educational worksheets at kiddoworksheets.com
Copyright © 2021 - www.kiddoworksheets.com | All rights reserved