More or Less Worksheet

Name : _____ Date : _____

Count the number of fruits then write the correct number on the circle. Compare the two numbers on the circle then choose more or less to complete the sentences

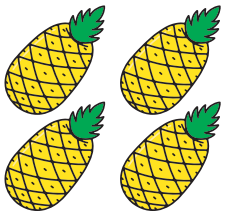

is more / less than

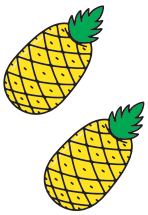

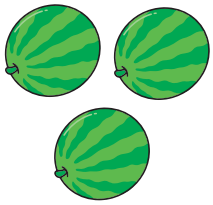

is more / less than

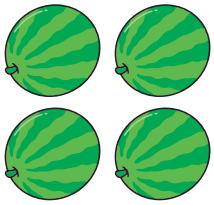

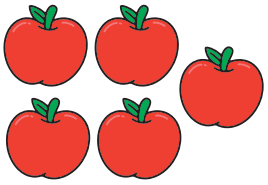

is more / less than

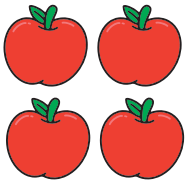

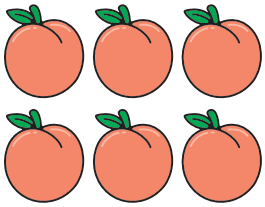

is more / less than

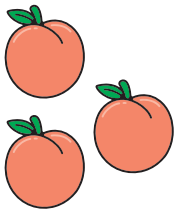

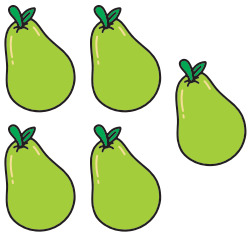

is more / less than

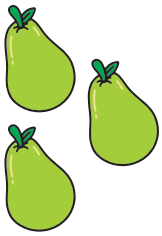

Copyright © 2024 - www.kiddoworksheets.com | All rights reserved