

What time is it?


Name : _____

Date : _____


Draw the hands on the clock face to show the time




4:30




8:50




10:25



2:30



5:00



6:15