

What time is it?


Name : _____

Date : _____


Draw the hands on the clock face to show the time




2:30




7:45




10:10



11:25



3:50



12:15