

What time is it?


Name : _____

Date : _____

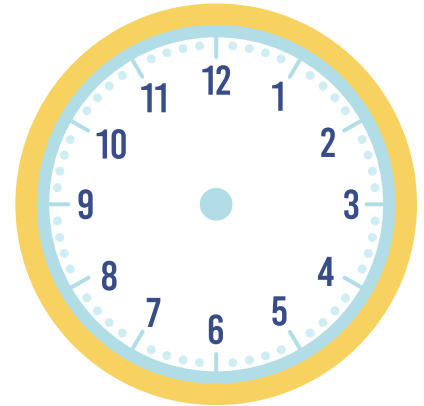
Draw the hands on the clock face to show the time




2:30




6:45




5:00



8:20



3:30



4:15